True or False?

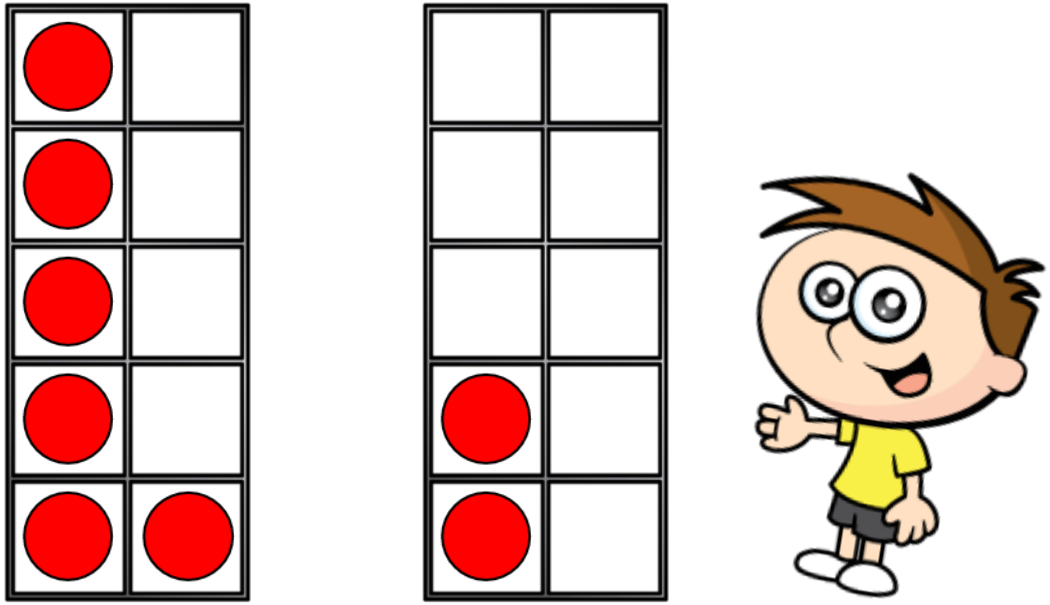

Teddy has made 62

White Rose Maths

True or False?

False

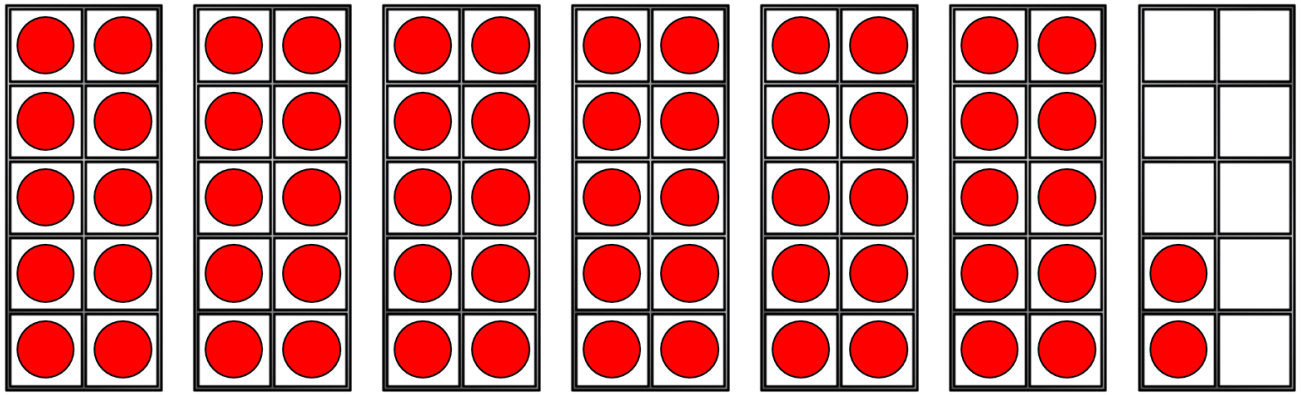

Teddy has made 6 and 2

62 needs 6 full tens and 2 ones

White Rose Maths