Think together

1 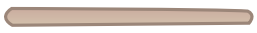 is 55 cm. Which bone is shorter,

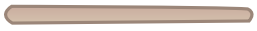 or 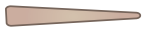 ?

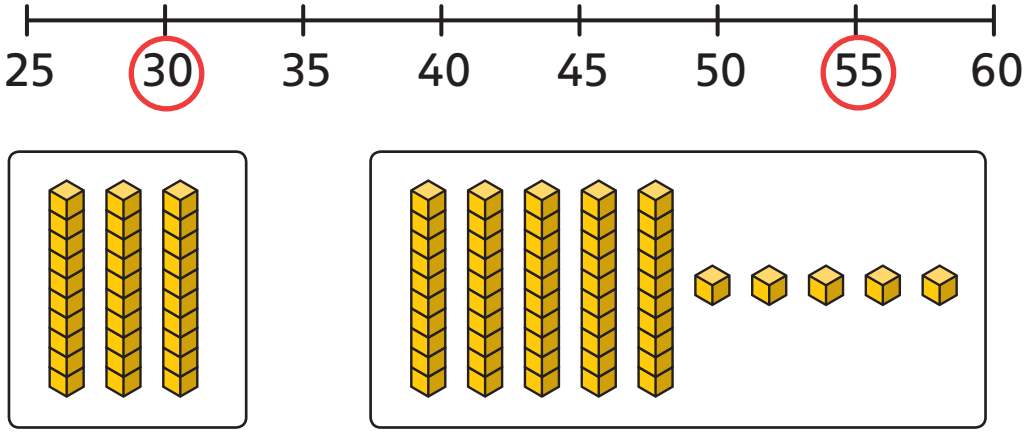

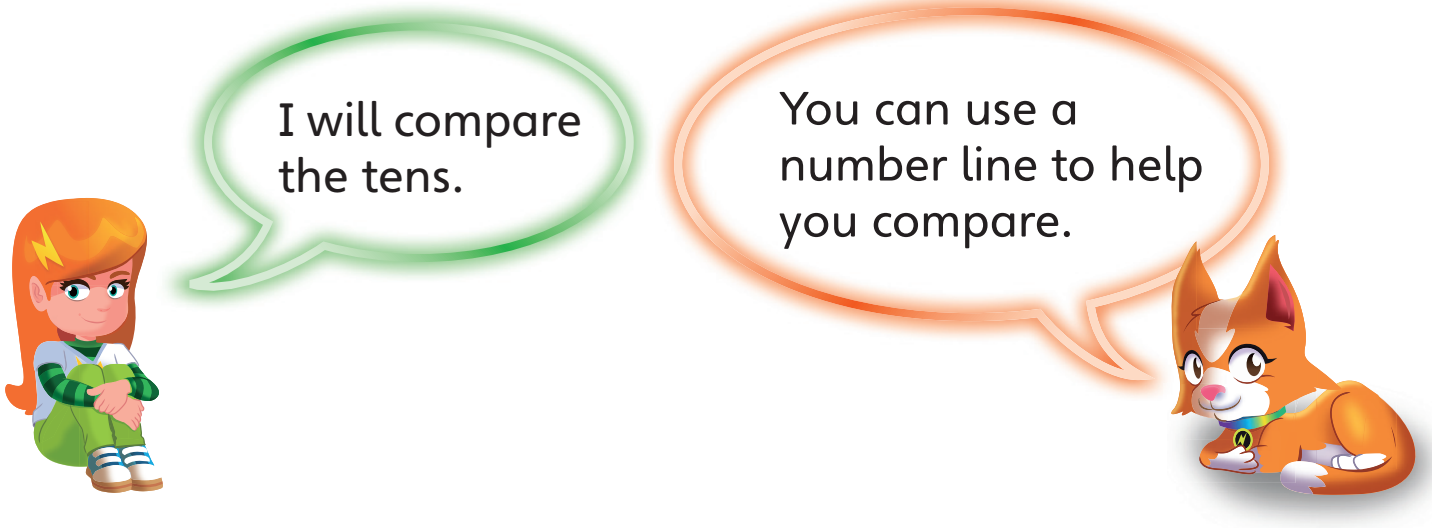

30 is _____ than 55.

30 ◯ 55

The _____ bone is shorter.

Thigh bone 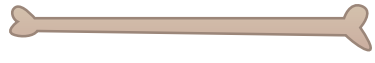

Shin bone 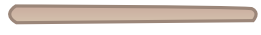

Leg bone 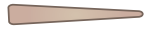

© Pearson Education Ltd 2018

2 Use <, > or = to compare these amounts.

a)

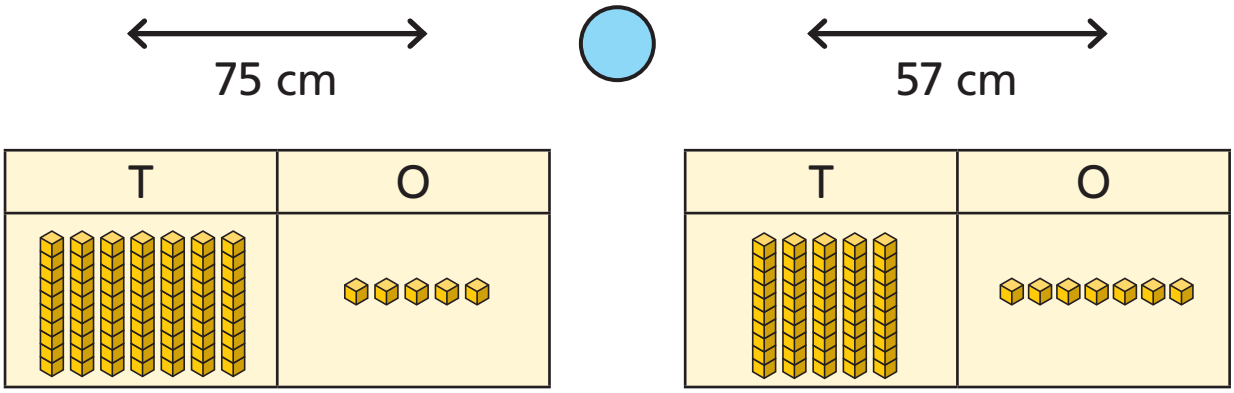

b)

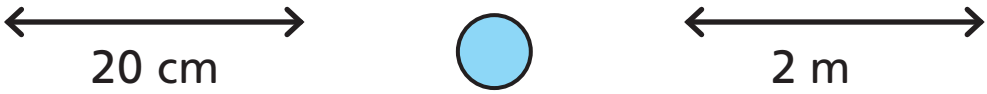

c)

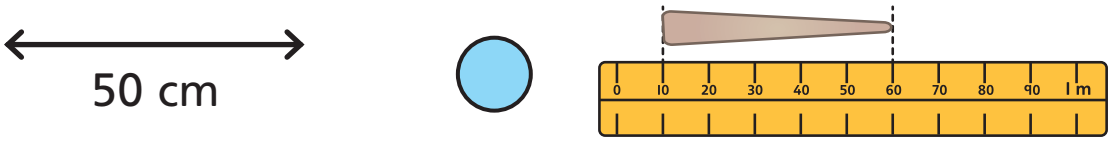

3 Daisy has an object that is 40 cm tall.

Find and measure three things taller than it and three things smaller than it.

CHALLENGE

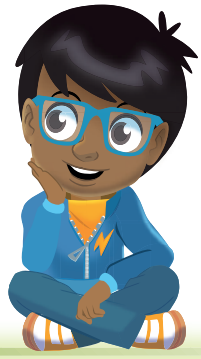

My ruler only goes up to 30 cm. I wonder if there is something else I can use.

© Pearson Education Ltd 2018

→ Practice book 2B p64