Maths

Today, I'd like you to answer some questions about polygons but here is some useful information to help you.

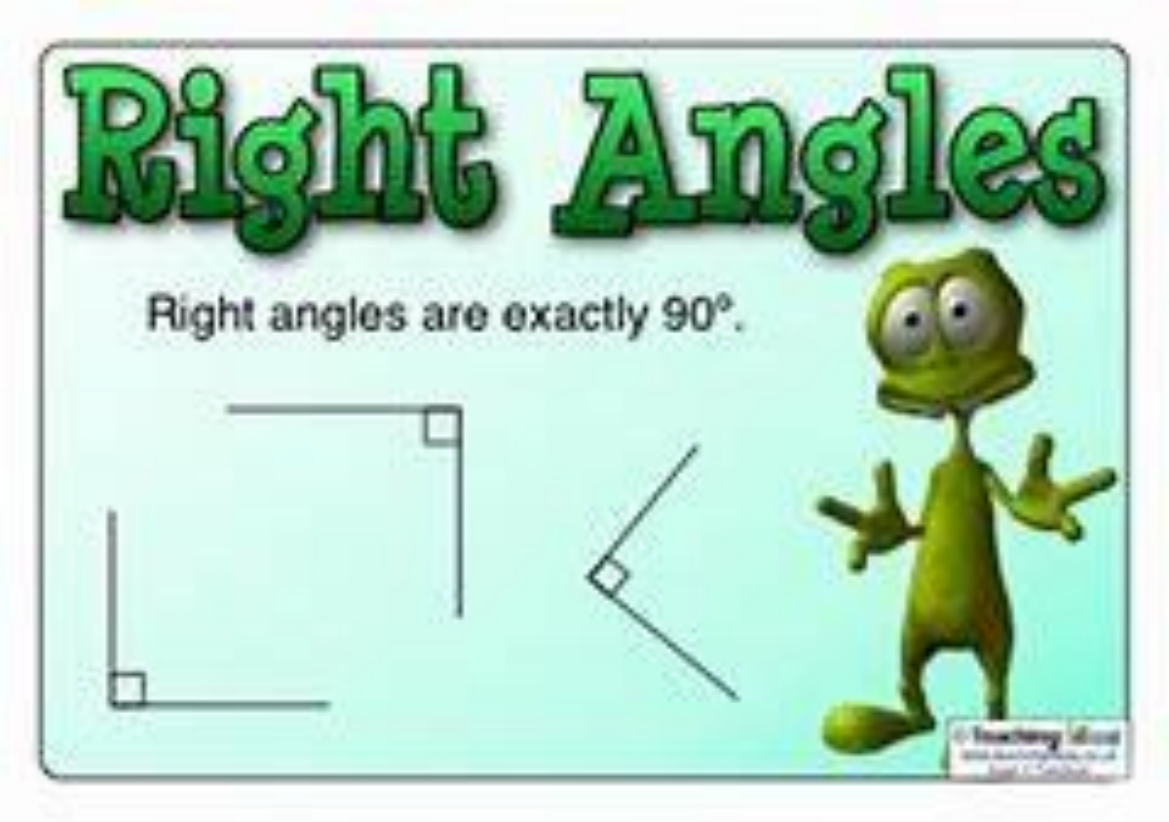

Lines – Parallel lines - never meet, touch or cross.

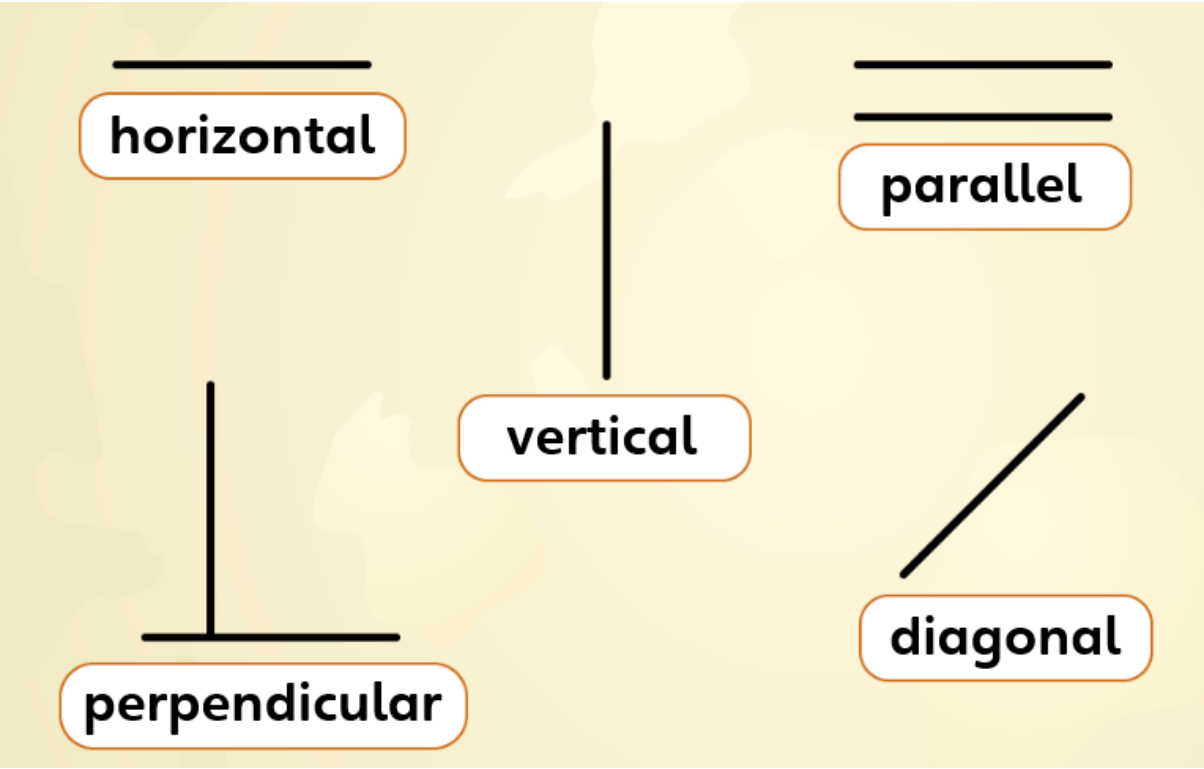

Perpendicular lines - two lines which meet at a right angle (90 degrees).

Remember, a polygon is a 2-dimensional shape, made of straight lines, and the shape is "closed" (all the lines connect up).

Answer the questions below in your home learning book:

Answer the questions about each polygon.

1. How many right angles are there?
2. Are any lines parallel?
3.

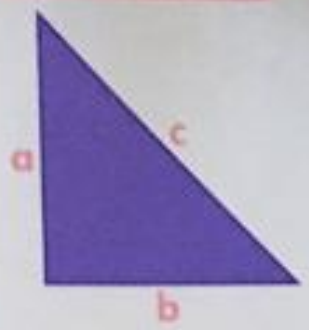

Which lines are perpendicular?

4. How many pairs of parallel lines are there?
5.

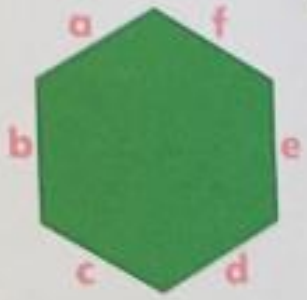

Are any lines horizontal?

6. Which lines are vertical?
7. Which are horizontal?
8.

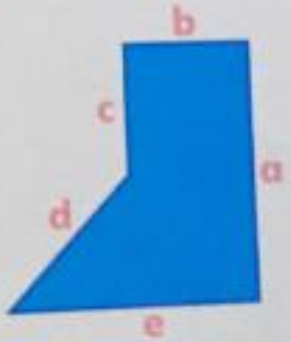

How many pairs of parallel sides are there?

9.

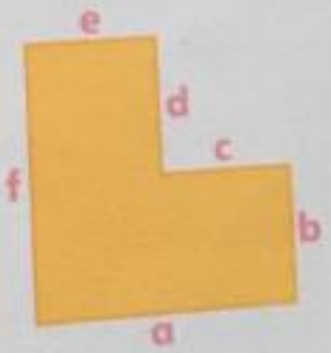

Which lines are parallel to side f?
10. Are the lines parallel to side f vertical or horizontal?
11. How many sides are perpendicular to side f?