Imogen is reading a book. The clocks show when she started and when she finished.
Write the start and finish time in words. Then calculate the amount of time she spent reading each day.

day	start	finish	duration
Monday	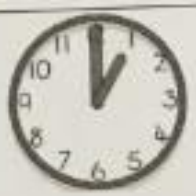 _____	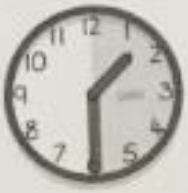 _____	
Tuesday	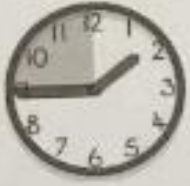 _____	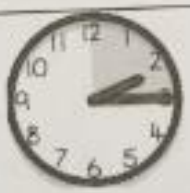 _____	
Wednesday	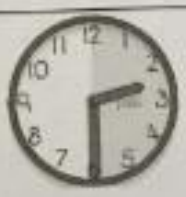 _____	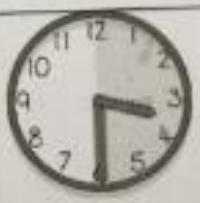 _____	
Thursday	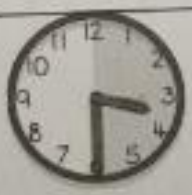 _____	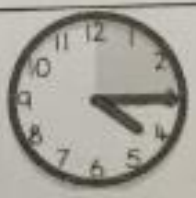 _____	
Friday	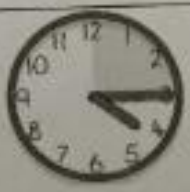 _____	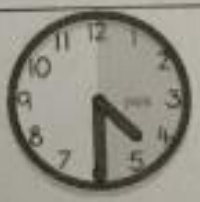 _____	

How much time did she spend reading altogether?