Year 3 Maths Homework 18-3-19

Blue group

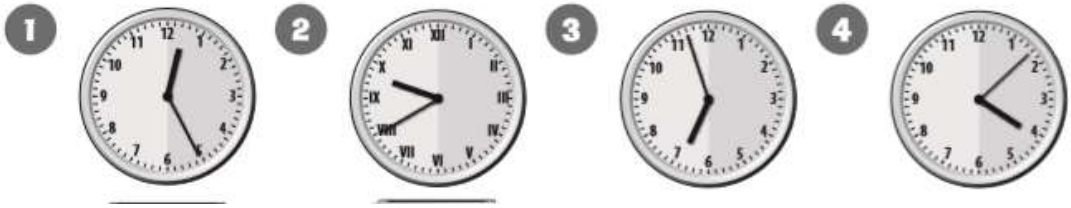

In your maths homework book write the times for these analogue clocks in words.

5. The time on clock number 1 is slow by 15 minutes, what should the time be - write in words?

Green and red groups

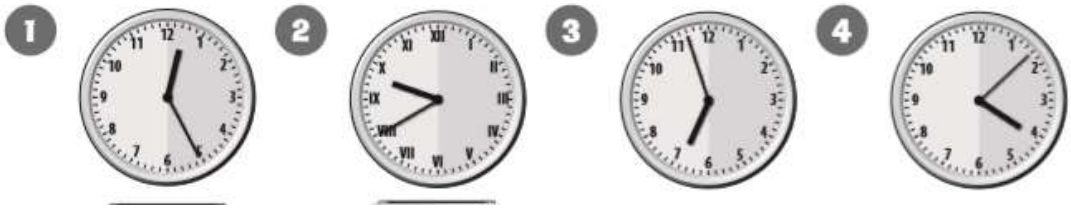

Write the times for these analogue clocks in words.

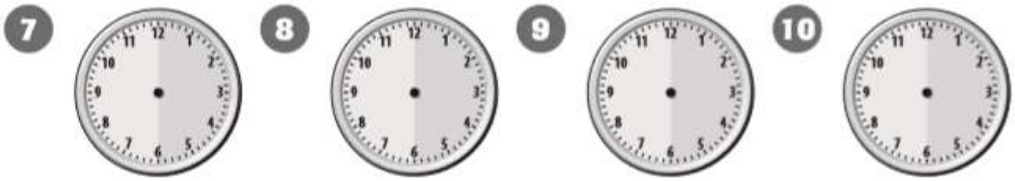

20 minutes late

All the morning trains are running 20 minutes late. Draw the time on the station clock when they actually arrive.

The train is due at:

8:20 9:40 10:35 11:25

The train arrives at:

Purple and yellow groups

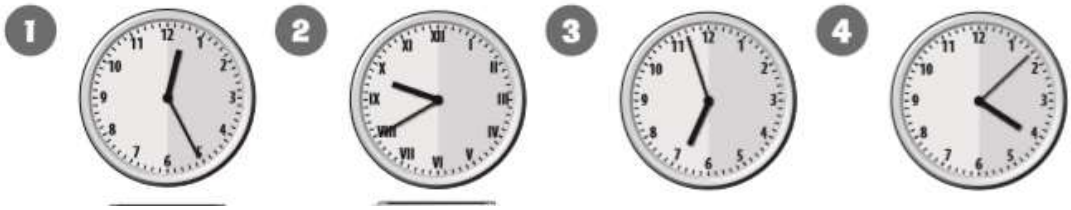

Write the times for these analogue clocks in words.

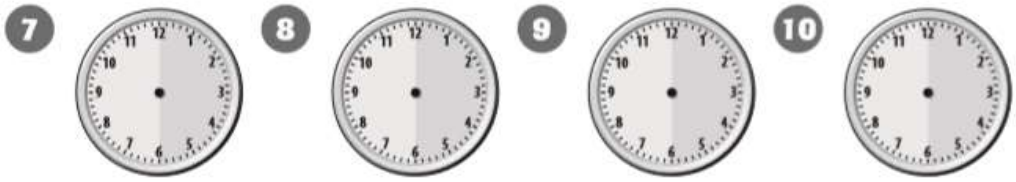

20 minutes late

All the morning trains are running 20 minutes late. Draw the time on the station clock when they actually arrive.

The train is due at:

8:20 9:40 10:35 11:25

The train arrives at:

Dastardly difference

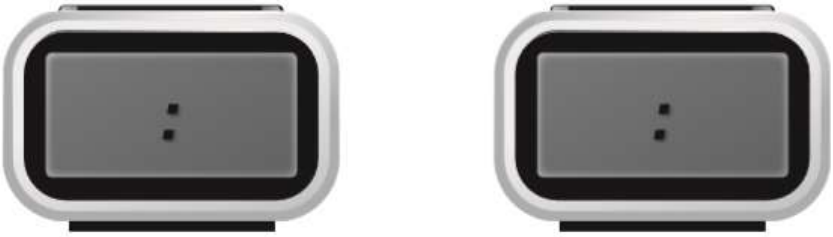

11 Write a pair of times 15 minutes apart.
All the digits must be different!