Maths Homework – Green and red groups 12/11/18

Money

Counting coins

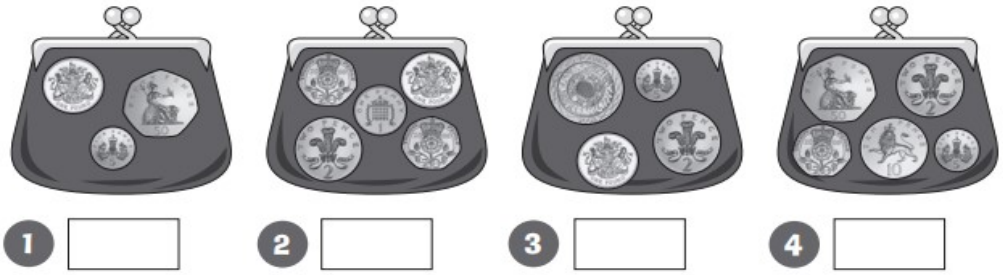

Write the amount in each purse.

1 ☐ 2 ☐ 3 ☐ 4 ☐

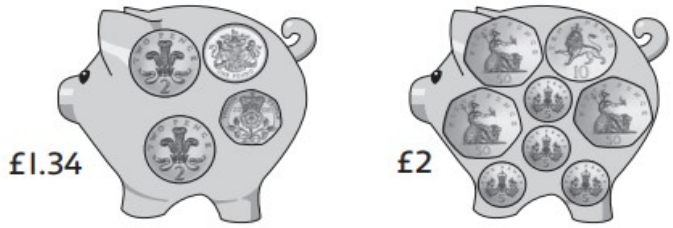

Write the coin that is missing from each box.

5 ☐ 6 ☐

You have £2

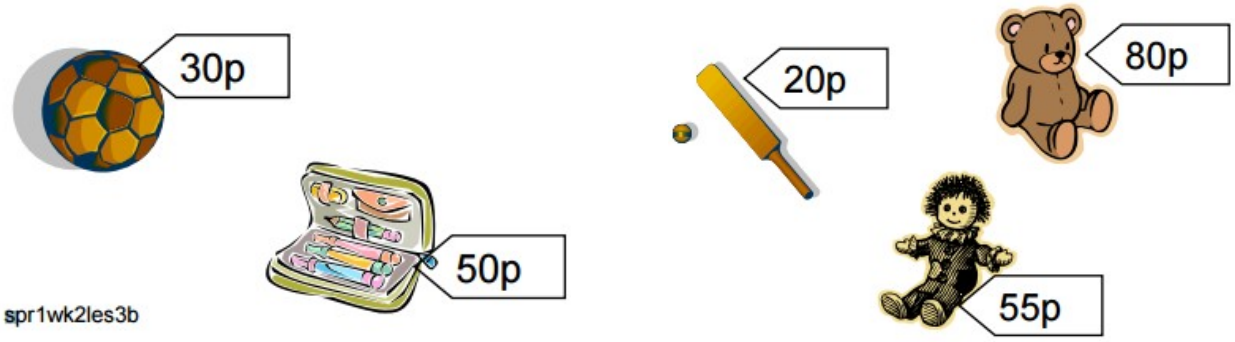

How many different things can you buy with your money?

Make **5** different lists – write down what you have bought and the total cost of each list.

E.g. List 1 A pencil case, 2 footballs and a teddy bear
50p + 60p + 80p = 190p = £1.90