Telling the Time

Blue group – Complete questions 1-5.

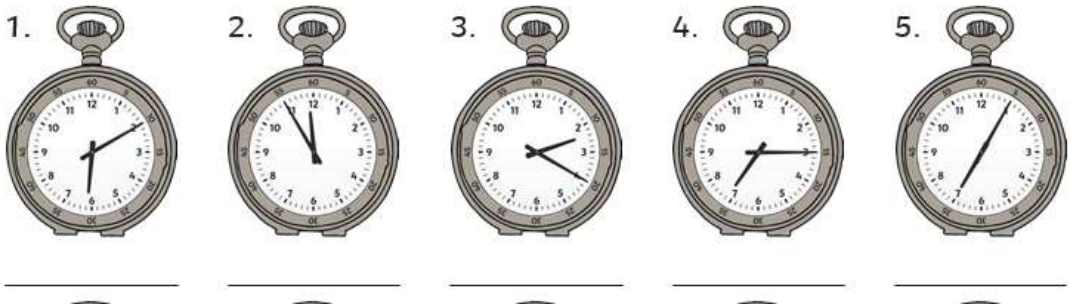

What time are these watches showing?

Green and red groups – Complete questions 6-14.

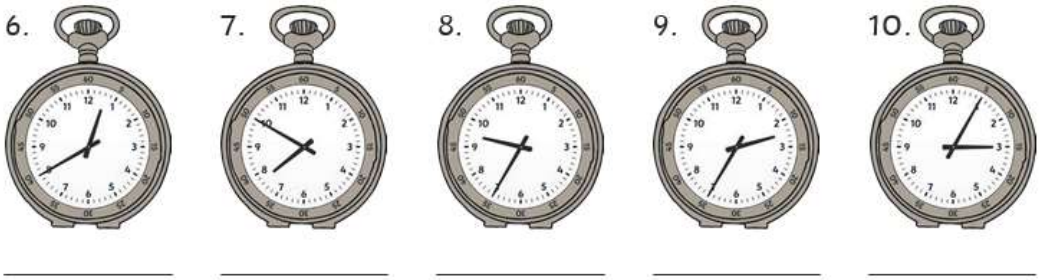

What time are these watches showing?

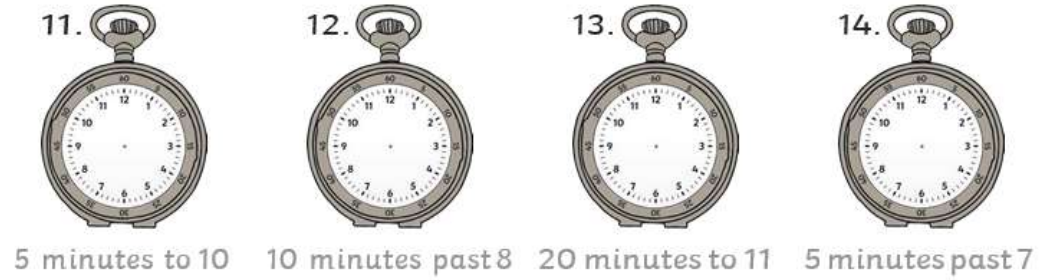

The hands of the professor's pocket watch have fallen off! Draw them on so he knows what time it is.

Purple and yellow groups – Complete questions 1-6.

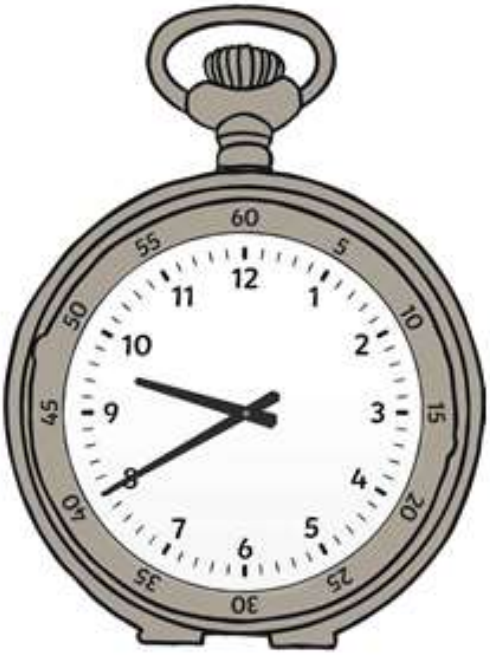

Professor Pike's pocket watch never tells the correct time!

Write down what the watch says if the real time was:

20 minutes to 10

1. 5 minutes slow _____
2. 15 minutes fast _____
3. 10 minutes slow _____
4. 20 minutes fast _____
5. 15 minutes slow _____
6. 25 minutes fast _____